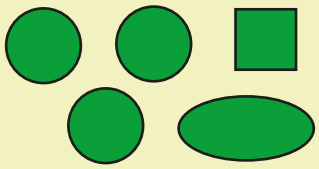

What fraction of the shapes are oval ?

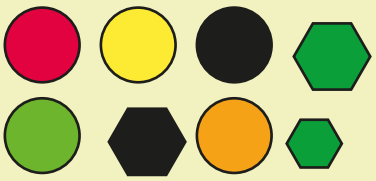

What fraction of the shapes are hexagons ?

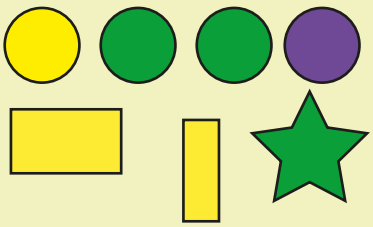

What fraction of the shapes are circles ?

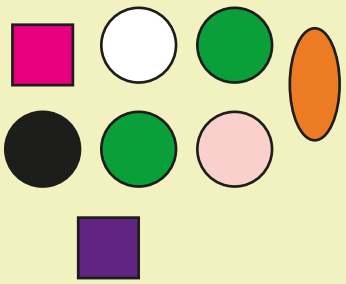

What fraction of the shapes are squares ?

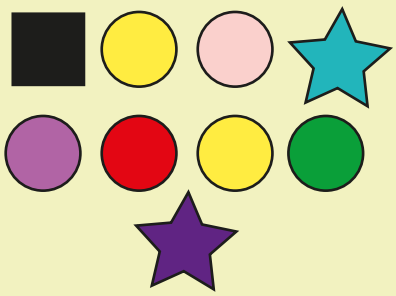

What fraction of the shapes are stars ?

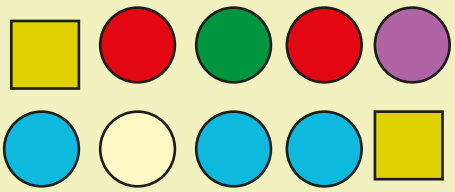

What fraction of the shapes are circles ?

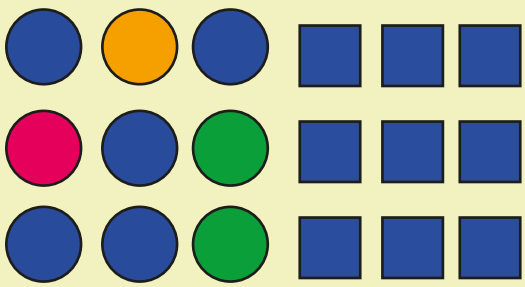

What fraction of the shapes are squares ?

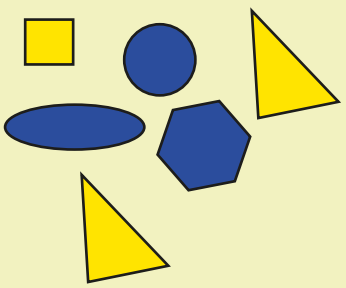

What fraction of the shapes are triangles ?